CHAPTER 3

REVIEW

POLYGON INTERIOR ANGLES SUM

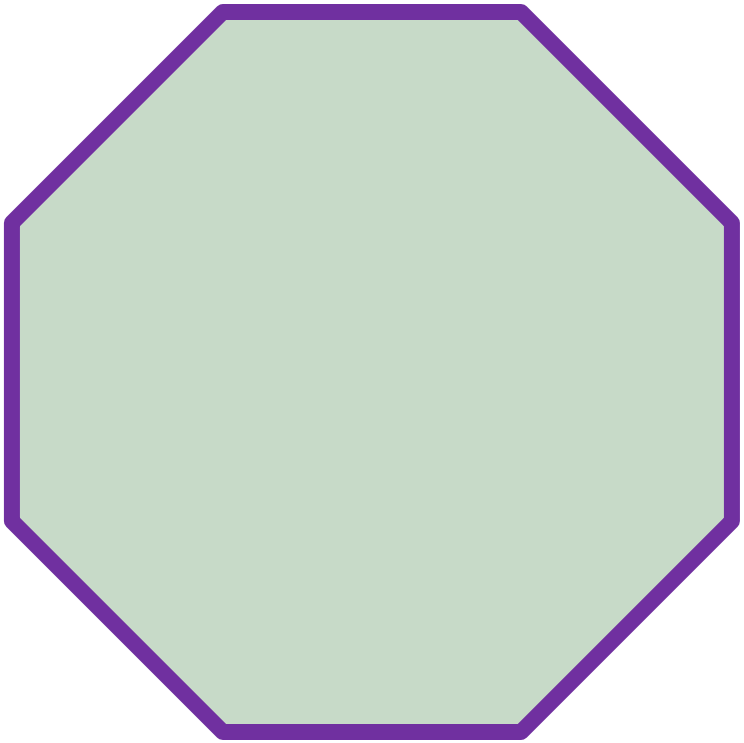

The formula to figure the sum of all the angles in a polygon with n sides is:

Find the sum of all the interior angles.

1)

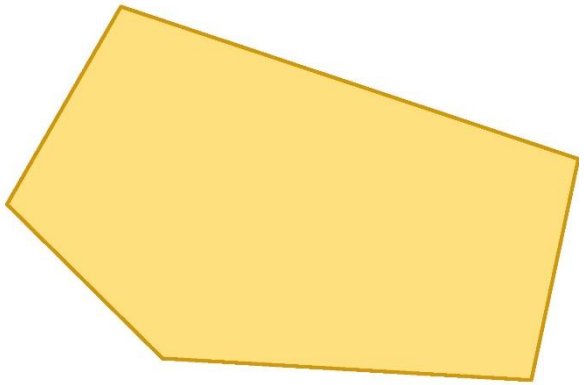

2)

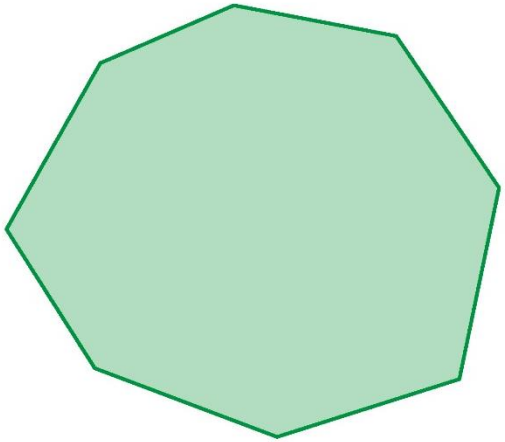

In the following regular polygon, what is the measure of one angle.

3)

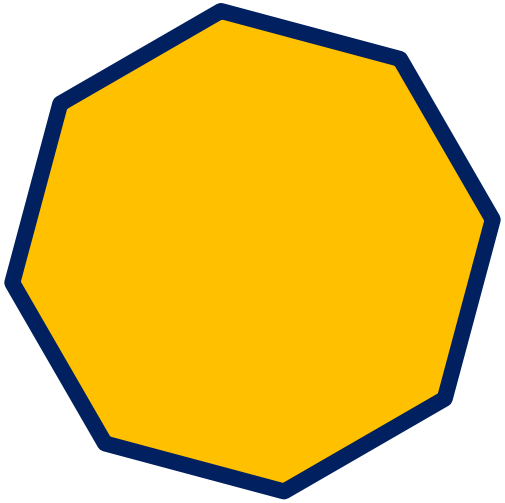

Find the missing angle.

4)

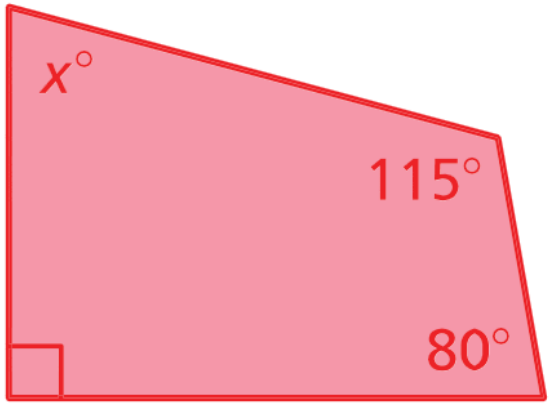

Find the missing angle.

5)

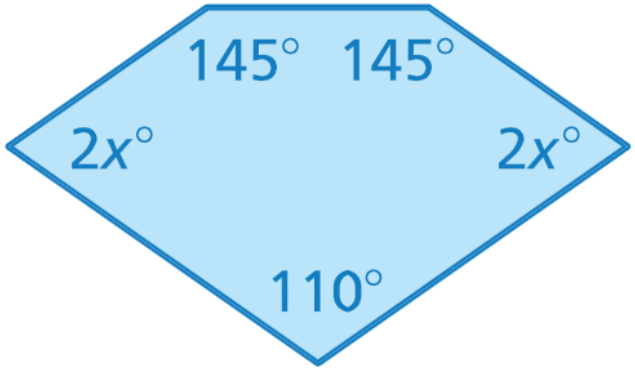

Find the missing angle.

6)

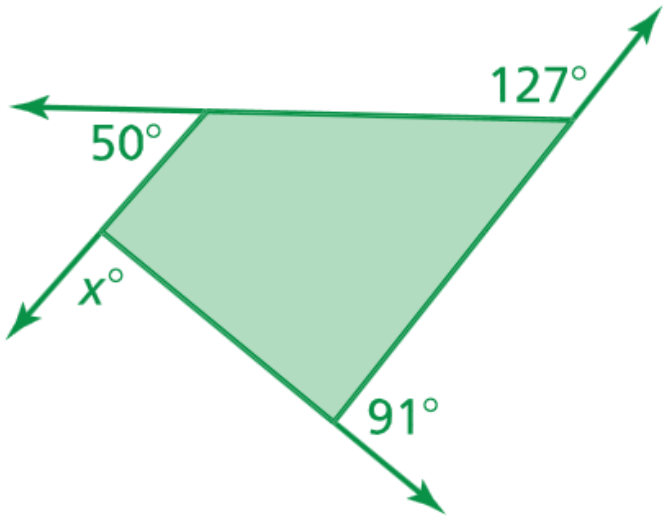

Find the missing angle.

7)

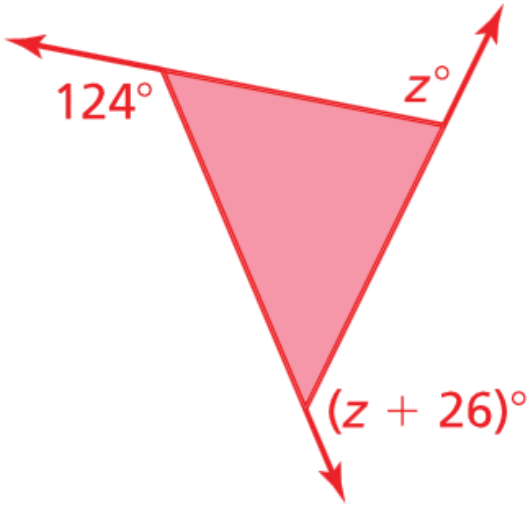

8)

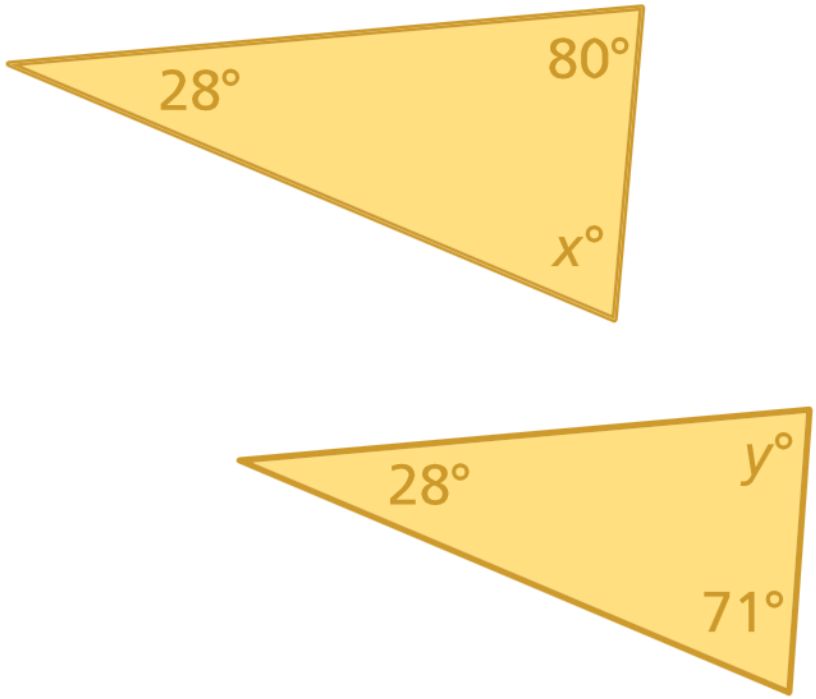

Tell whether the triangles are similar. Explain.

9)

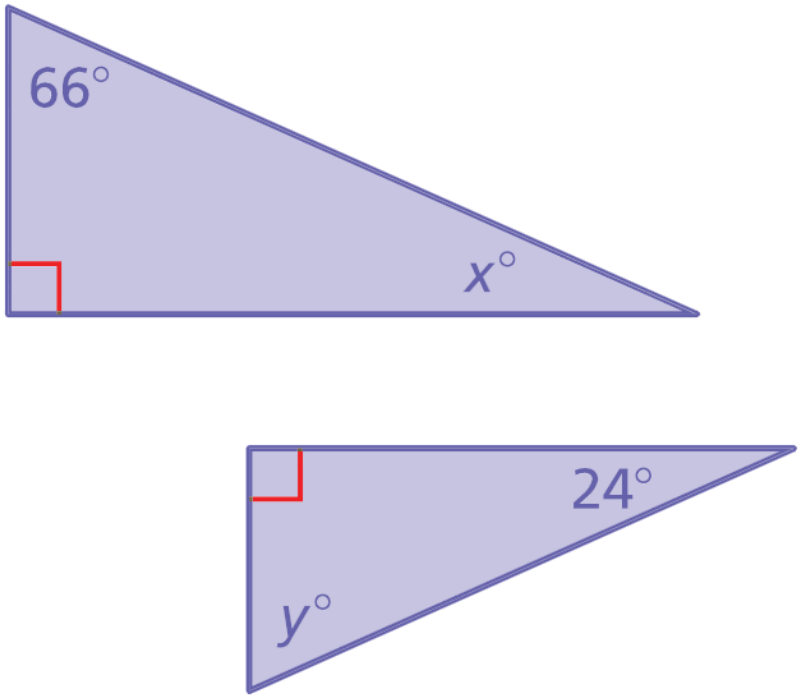

Tell whether the triangles are similar. Explain.

10)

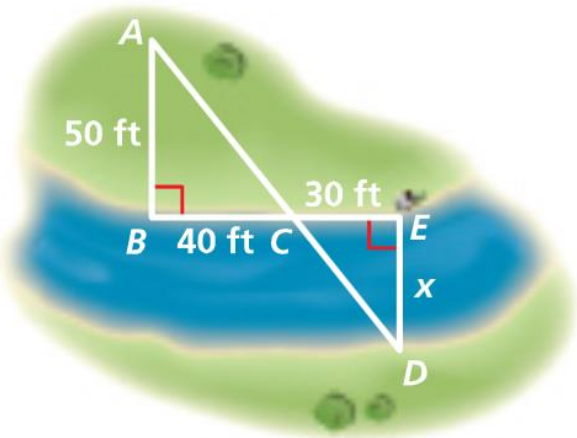

You plan to cross a river and want to know how far it is to the other side. You take measurements on your side of the river and make the drawing shown.

a. Explain why $\triangle ABC$ and $\triangle DEC$ are similar.

b. What is the distance x across the river?

11) A person that is 5 feet tall casts a 3-foot-long shadow. A nearby telephone pole casts a 12-foot-long shadow. What is the height h of the telephone pole?